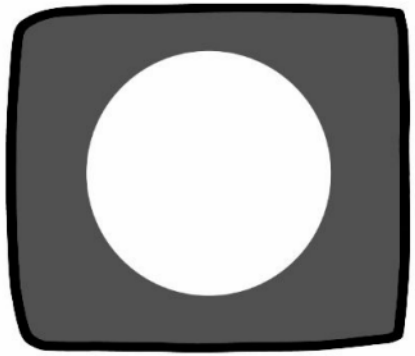

Full Moon

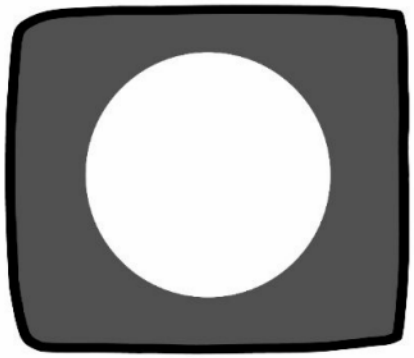

Moon Book by: _____

_____

_____

Days after full moon:

22	23	24	**25**	26	27	28

Four weeks

MYSTERY science

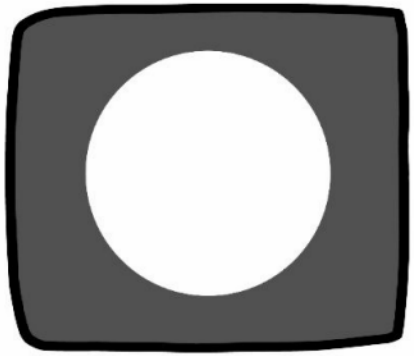

When can you see the full moon?

Half Moon

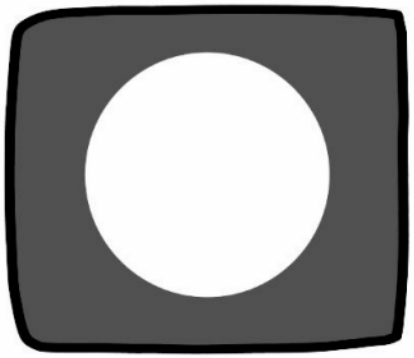

Days after full moon:

1	2	**3**	4	19	20	21

Three weeks

Half Moon

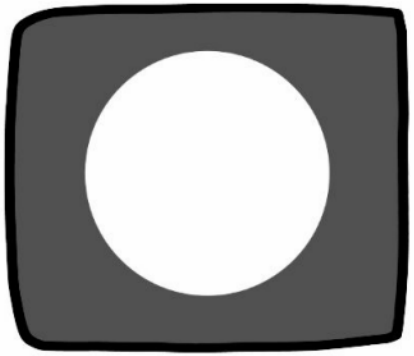

Days after full moon:

15	16	**17**	18	5	6	**7**

One week

Crescent Moon

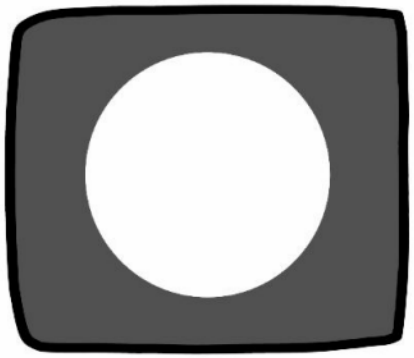

Days after full moon:

8	9	10	**11**	12	13	14

Two weeks

Crescent Moon

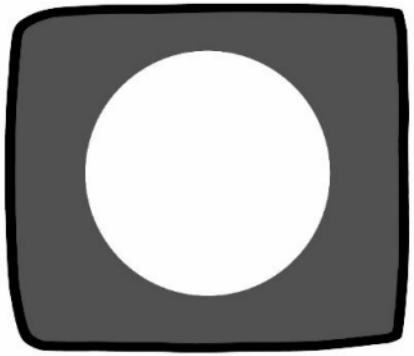

Days after full moon: